DIRECTORATE FOR QUALITY AND STANDARDS IN EDUCATION
Department for Curriculum Management and eLearning
Educational Assessment Unit

Annual Examinations for Primary Schools 2011

YEAR 4 **MATHEMATICS** **TIME: 1h 15min**

Name: _____ **Class:** _____

1. Fill in:

a)	45 + 72 = ☐
b)	176 + ☐ = 234
c)	What is the **difference** between 37 and 45? ☐
d)	What are three **lots** of 8? ☐
e)	**Divide** 48 by 4. ☐
f)	How many **ℓitres** in 2000 mℓ? ☐
g)	Which is heavier? 4500 g $3\frac{1}{2}$ Kg ☐
h)	A **cylinder** has ☐ edges.
i)	What is 30 minutes **earlier** than 2:45? ☐
j)	What is 2c **less than** €1? ☐
k)	What is 472 rounded to the nearest 100? ☐
l)	What is the next number in the sequence? 626, 616, 606, _____.

2.

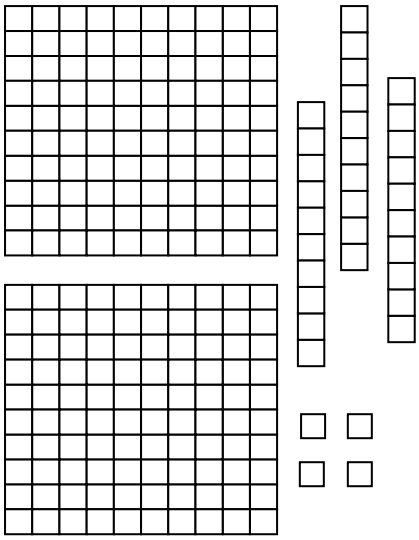

Complete.

a) How many squares (□) in all?

b) Write the answer in words.

c) How many hundreds, tens and units in three hundred and eight?

H	T	U

3. Match.

a) The capacity of a kettle is **less than** •

b) The capacity of a bucket is **more than** •

c) The height of a desk is **more than** •

d) The height of a door is **less than** •

6 metres

30 cm

100 mℓ

5000 mℓ

4. Complete.

a)

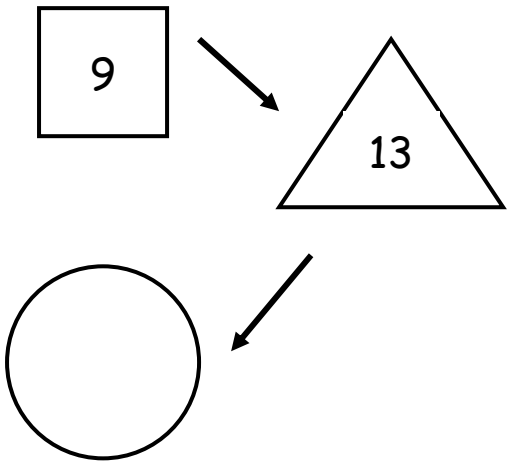

Double the number in the **square**.

Add the answer to the number in the **triangle**.

Write the result in the circle.

b)

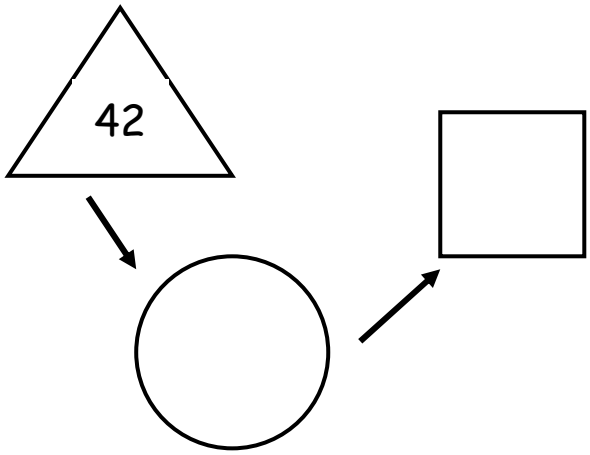

Halve the number in the triangle.

Divide your answer by 3.

Write the result in the **circle**.

Subtract 2 from the number in the circle.

Write the result in the **square**.

5.

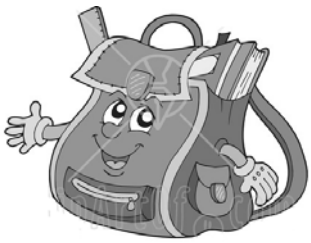

John is preparing his school bag.

The English books weigh 500 g each.

The Maths books weigh 300 g each.

a) John puts two English books and two Maths books in his bag.

Work out the **total weight** of the books in grams.

_____ g

b) **Write** your answer in **Kg** and **g**. ___ Kg ___ g

6. Write the missing numbers.

a) 10 ☐

38 ☐ 68

b) ☐ 20

55 ☐ 95

---

7. Circle the fraction that shows which part of the set …….

a)

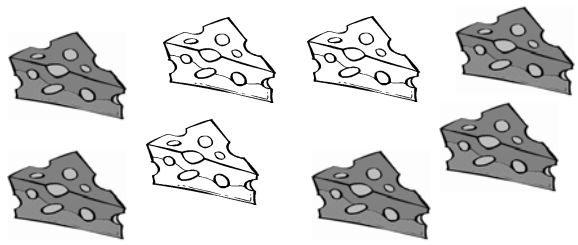

…….**is shaded**.

$\frac{5}{8}$ $\frac{3}{8}$ $\frac{5}{6}$

b)

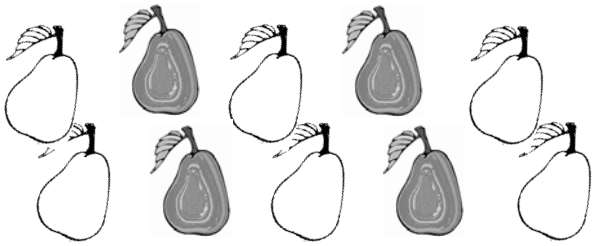

…….. **is not shaded**

$\frac{7}{10}$ $\frac{4}{10}$ $\frac{6}{10}$

c)

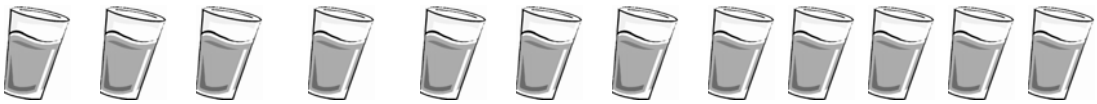

The picture shows 12 glasses.

Fill in:

i) $\frac{1}{4}$ of 12 glasses = ☐ glasses.

ii) $\frac{☐}{☐}$ of 12 glasses = 9 glasses.

8.

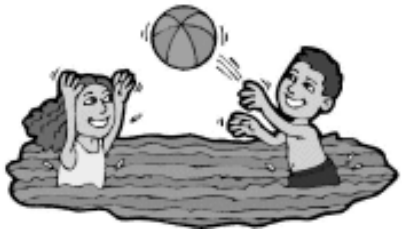

A group of children are going to the pool.

It costs 80c for a child to use the pool.

a) How much does it cost for a group of 10 children?

_____ c

b) Write the answer in Euro.

€_____

9.

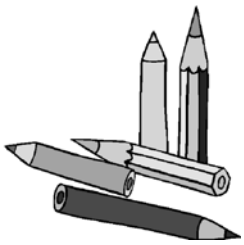

Pencils are sold in packs of 5.

A group of 48 children need **one pencil each**.

a) How many **packs** of pencils need to be bought?

____ packs

b) How many pencils are **left** unused?

____ left

c) How many **more children** could join in to use all the pencils bought?

____ children

10. a) Match the cards on the left to the correct answers on the right.

i)	56 + 27 + 57	equal to 100
ii)	6 lots of 5	greater than 100
iii)	Double 50	less than 100

b) Match the cards that have a **difference of 30**.

i)	76	137
ii)	40	106
iii)	167	70

11. Look at these shapes.

a)

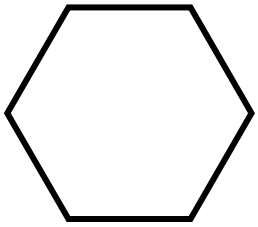

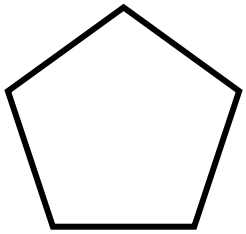

Name the shapes and **write** down the number of **lines of symmetry**.

Name: _____ Name: _____

Lines of Symmetry: _____ Lines of Symmetry: _____

b)

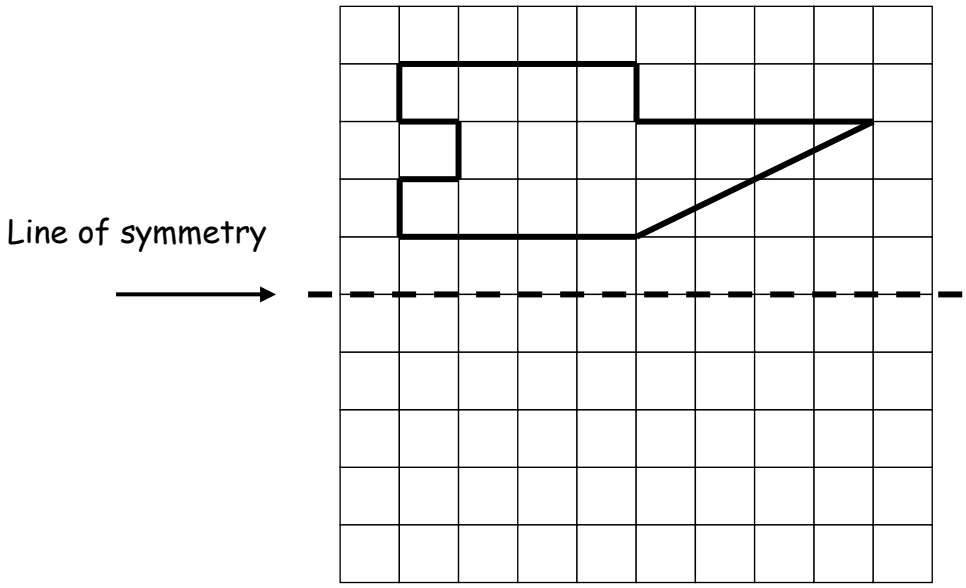

Draw the **reflection** of this shape on the other side of the line of symmetry.

12.

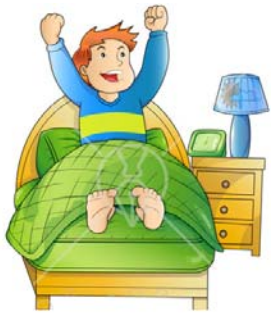

Ben usually wakes up at 7 o'clock.

a) Today he wakes up 3 hours **later**.

i) At what time does he wake up?

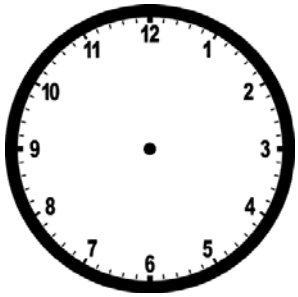

ii) **Mark** this time on the clock.

b) At **quarter past 11** he goes to grandma and stays there for 35 minutes. He then goes back home.

At what time does he go back home?

c)

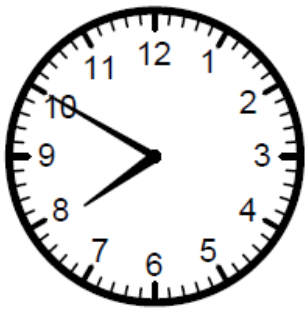

How many minutes from Clock A to Clock B?

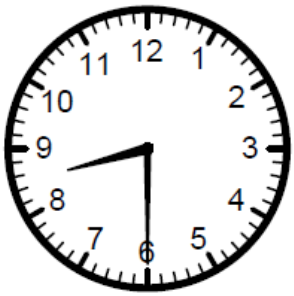

Clock A

7:50 a.m.

Clock B

8:30 a.m.

_____ minutes

13. Maria saves money in a piggy bank.

a)

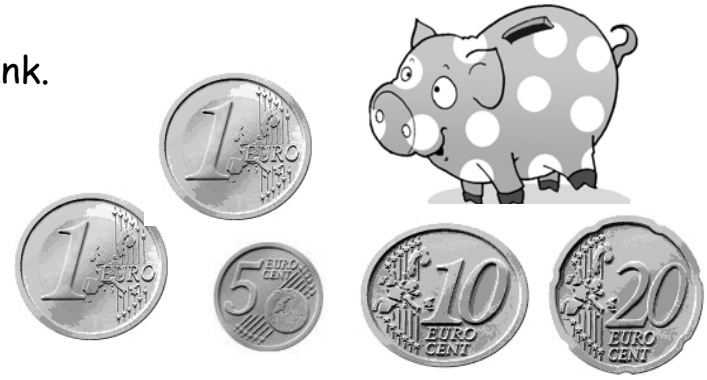

How much money does she have in the piggy bank?

€_____

b)

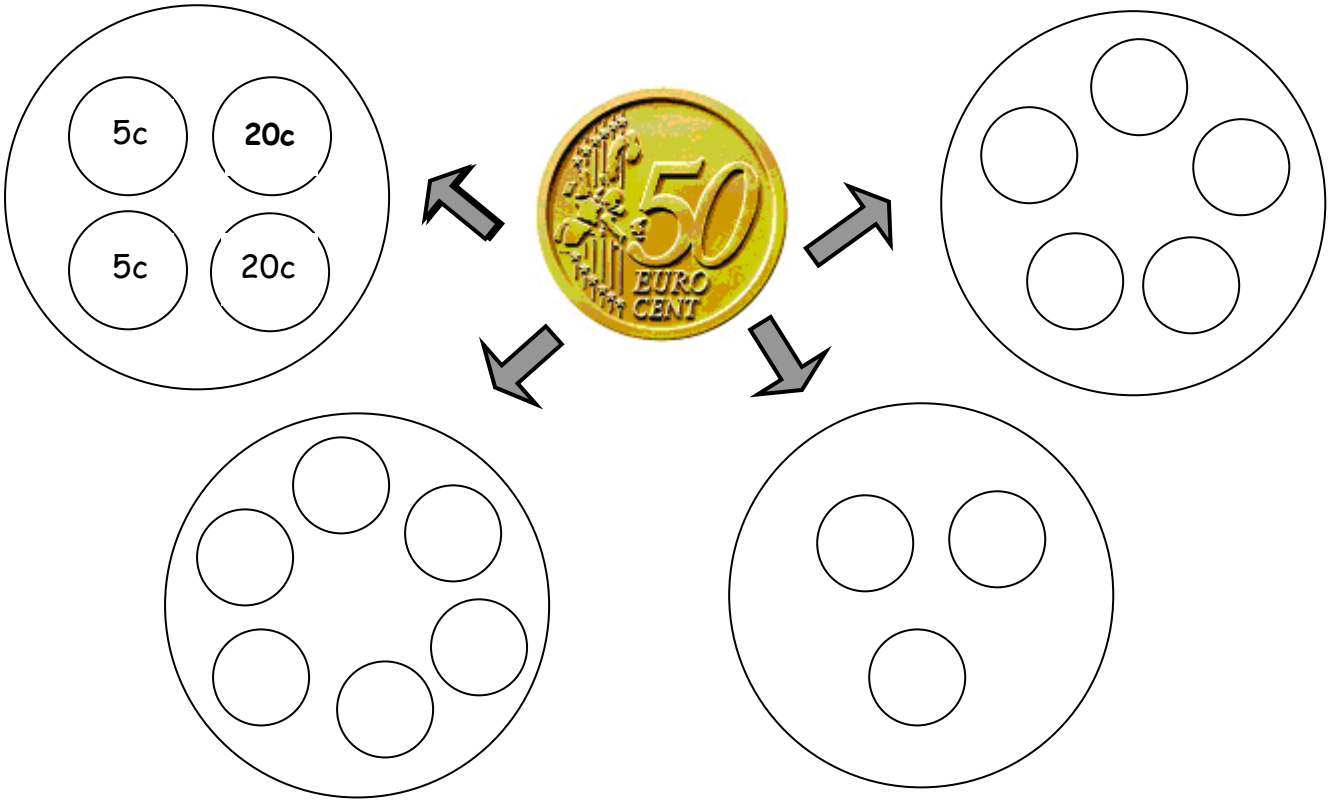

Show **three other ways** of making up 50c.

c)

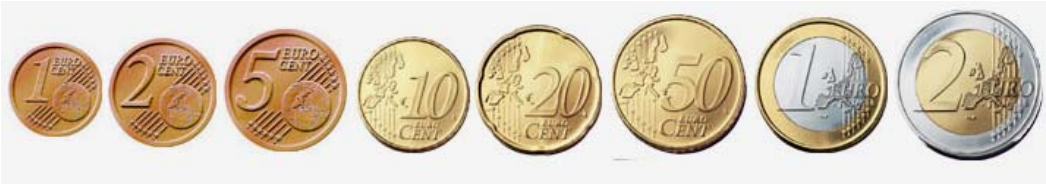

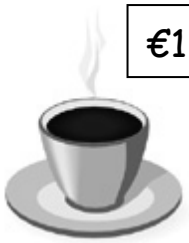

Put a ✓ in the box to show which **three coins** must be used to pay for the coffee.

€1.25

14.

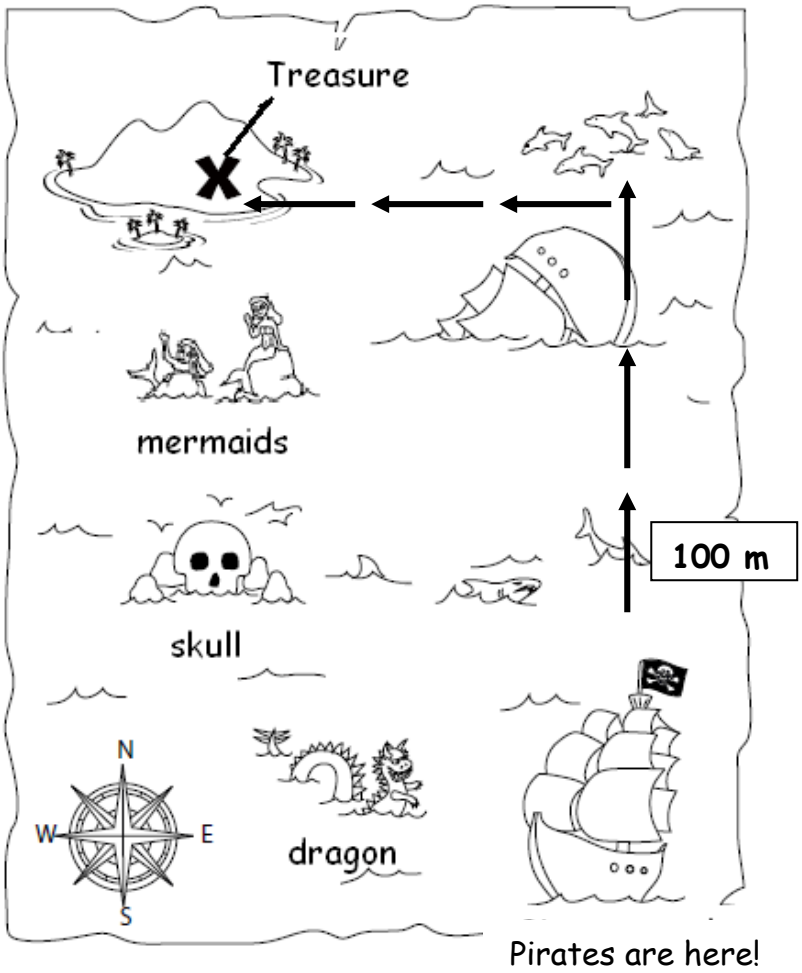

The pirates are looking for a treasure. This is the treasure map.

a) Use **compass points** to complete these sentences.

i) The dragon is _____ of the Pirates' ship.

ii) The mermaids are North of the _____.

b) **Each** arrow (↑) represents **100 m**.

What is the **distance** from the Pirates' ship to the Treasure?

_____ m

c) Fill in:

To get to the Treasure the Pirates have to go _____ m North and 300 m _____.

15.

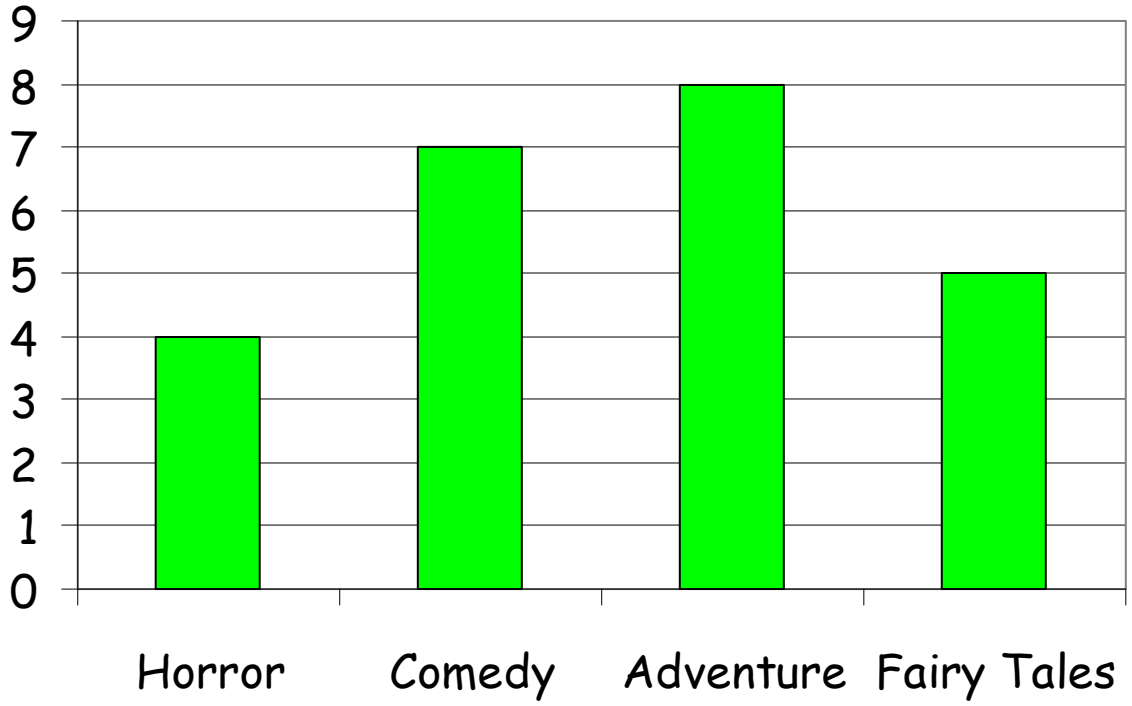

These are the children's favourite books in a Year 4 class.

a) Which are the **most** favourite books in class?

b) Which are the **least** favourite books?

c) How many **more** children **prefer** adventure books than fairy tales?

d) How many children are there in this class?

16.

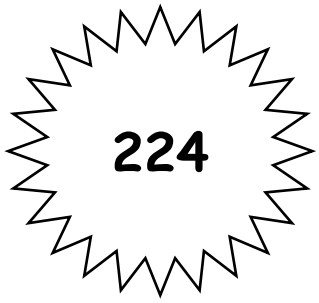

Four numbers are added to make the number **224**.

All the four numbers have **6** as the **unit digit**.

The **tens** digits are **all different**.

Find what the four numbers could be.

Give 3 possible answers.

END OF PAPER

Marks Scheme	Nos.	1 a - ℓ	12 × 2	=	24
		2 - 8	7 × 4	=	28
		9 - 16	8 × 6	=	48
				TOTAL	100